Telling Time Worksheets - Draw both the hands

Practice telling time worksheets with analog clocks

Draw both ***hands*** on each of the clock to show the time indicated. First one is done as an example, your job is to finish off the rest. ***(2nd grade math)***

3 : 15	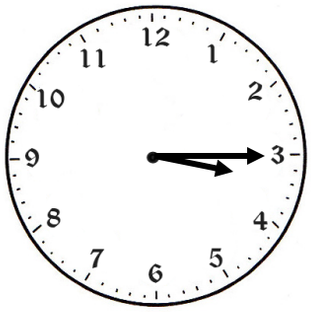	4 : 30	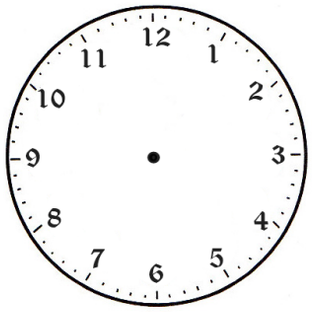
8 : 00	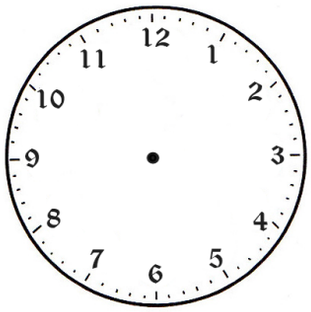	9 : 30	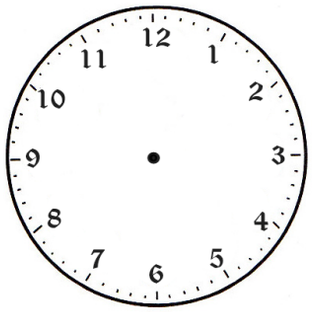
6 : 30	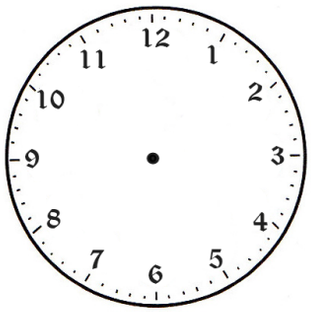	12 : 00	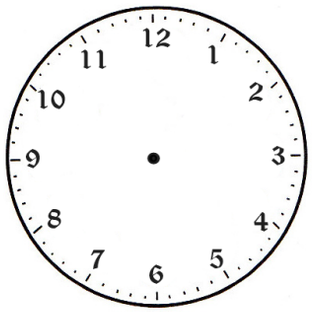
1 : 00	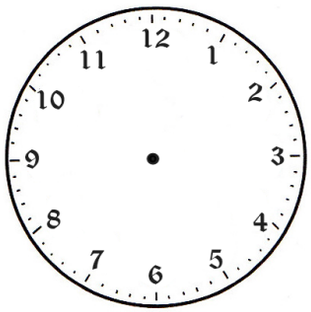	5 : 15	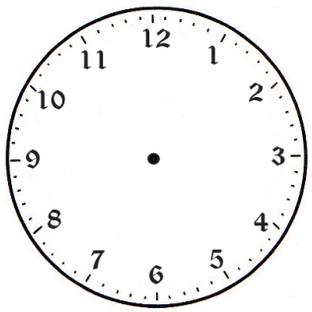
11 : 15	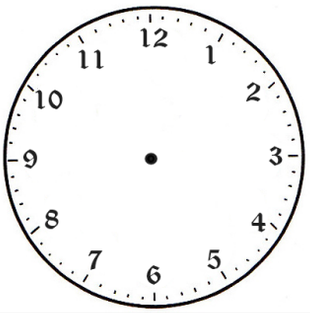	12 : 15	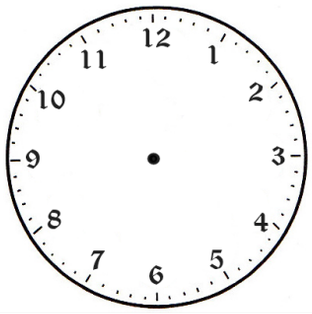

Worksheets By Guru Angad Educational